Name _____

Magic Circus Fun

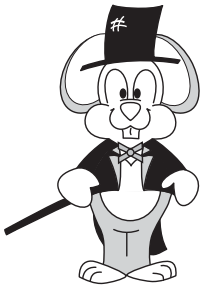

Help Rudy solve the following:

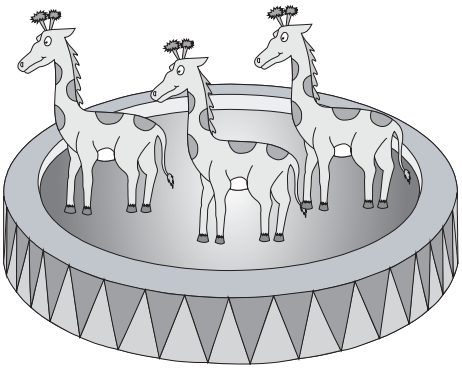

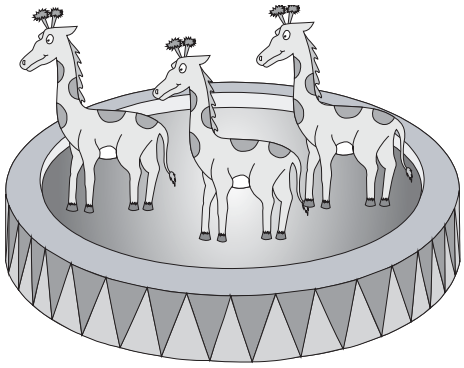

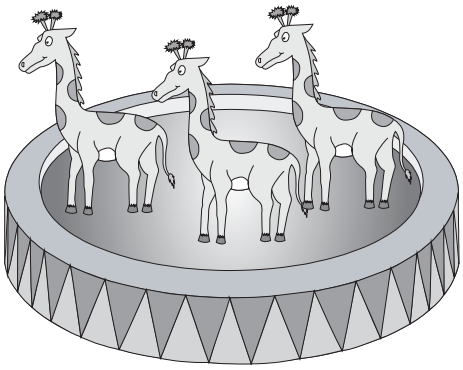

There are __3__ giraffes in each ring.
How many giraffes in total?
__3__ x __3__ = __9__

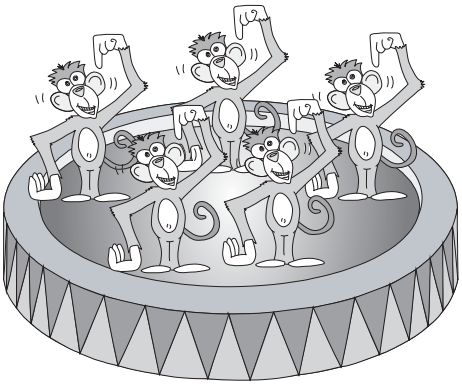

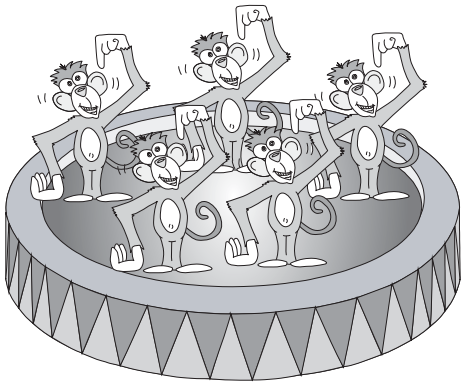

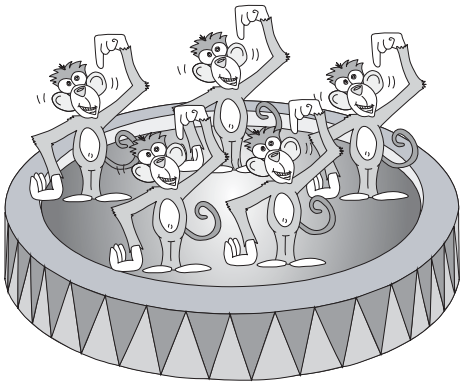

There are __5__ monkeys in each ring.
How many monkeys in total?
__5__ x __3__ = __15__

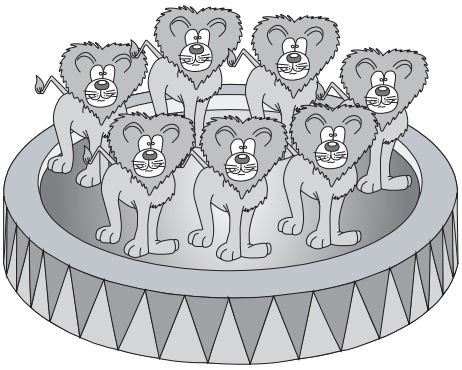

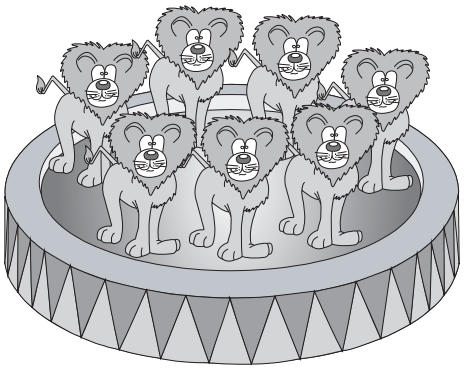

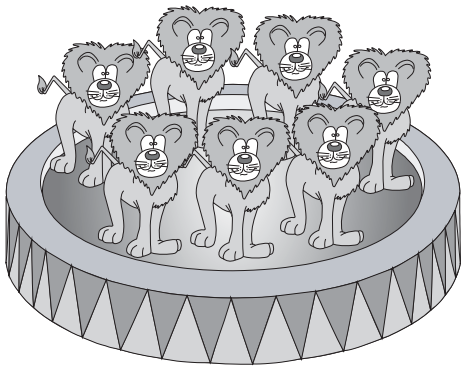

There are __7__ lions in each ring.
How many lions in total?
__7__ x __3__ = __21__